Name: _____

Count the fingers, write in the box and complete the addition .

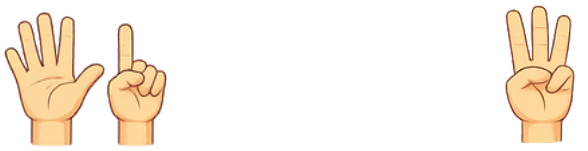

[ ] + [ ] = [ ]

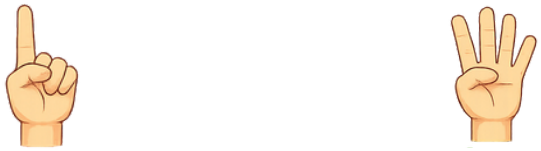

[ ] + [ ] = [ ]

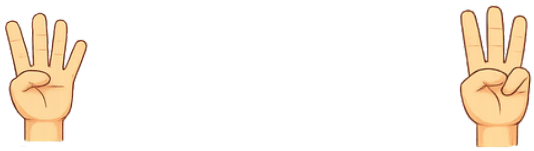

[ ] + [ ] = [ ]

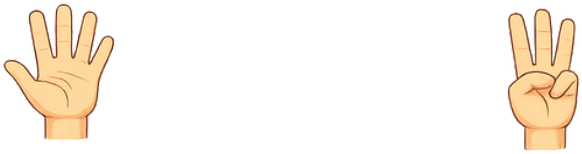

[ ] + [ ] = [ ]

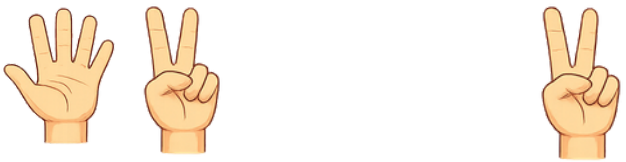

[ ] + [ ] = [ ]