Name: _____

Count the fingers and write the number in the box.

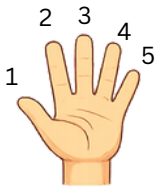

= 5

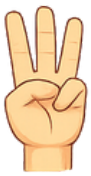

= ☐

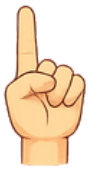

= ☐

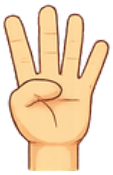

= ☐

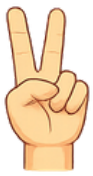

= ☐

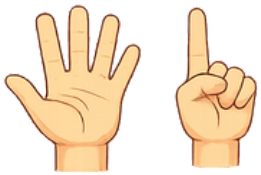

= ☐

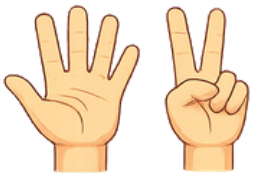

= ☐

Name: _____

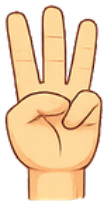

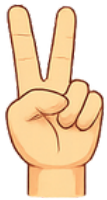

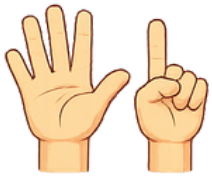

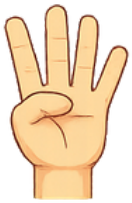

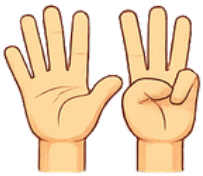

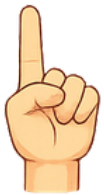

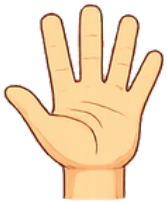

Draw a line to match.

4

8

3

1

5

2

6

Name: _____

Color the hand that shows the number.

3	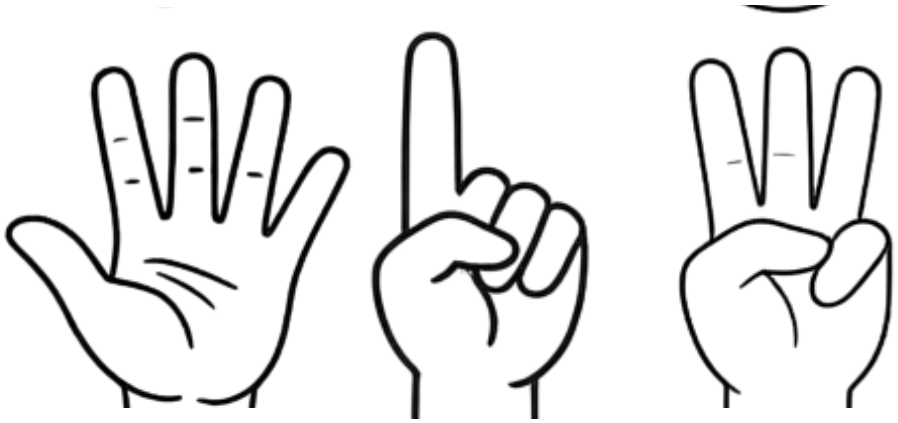
2	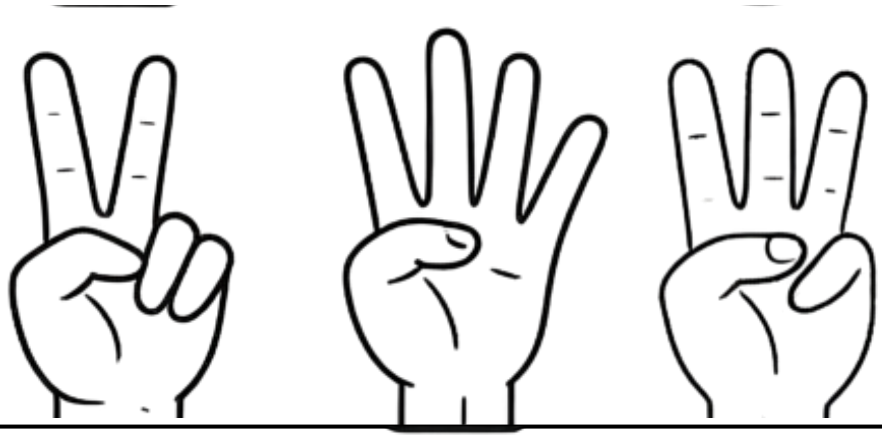
5	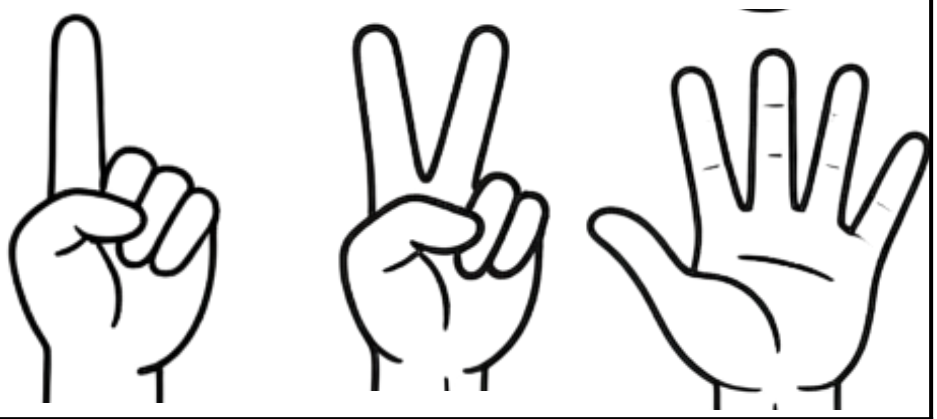
4	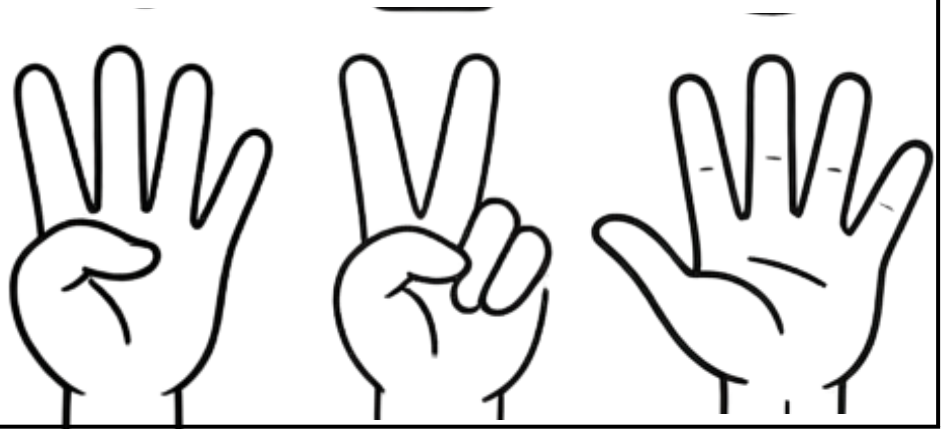

Name: _____

Count the fingers and circle the answer.

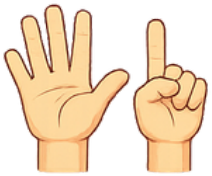	4	6	7
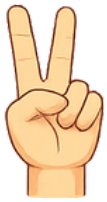	2	5	1
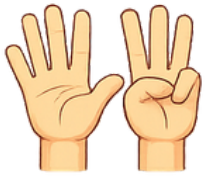	5	8	9
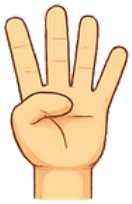	3	6	4
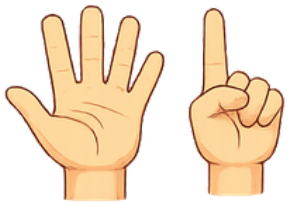	7	6	1
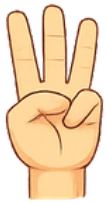	2	3	5
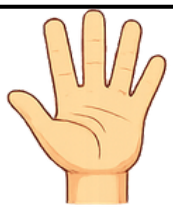	5	3	9
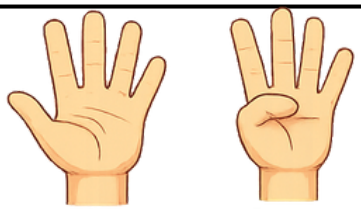	4	9	5

Name: _____

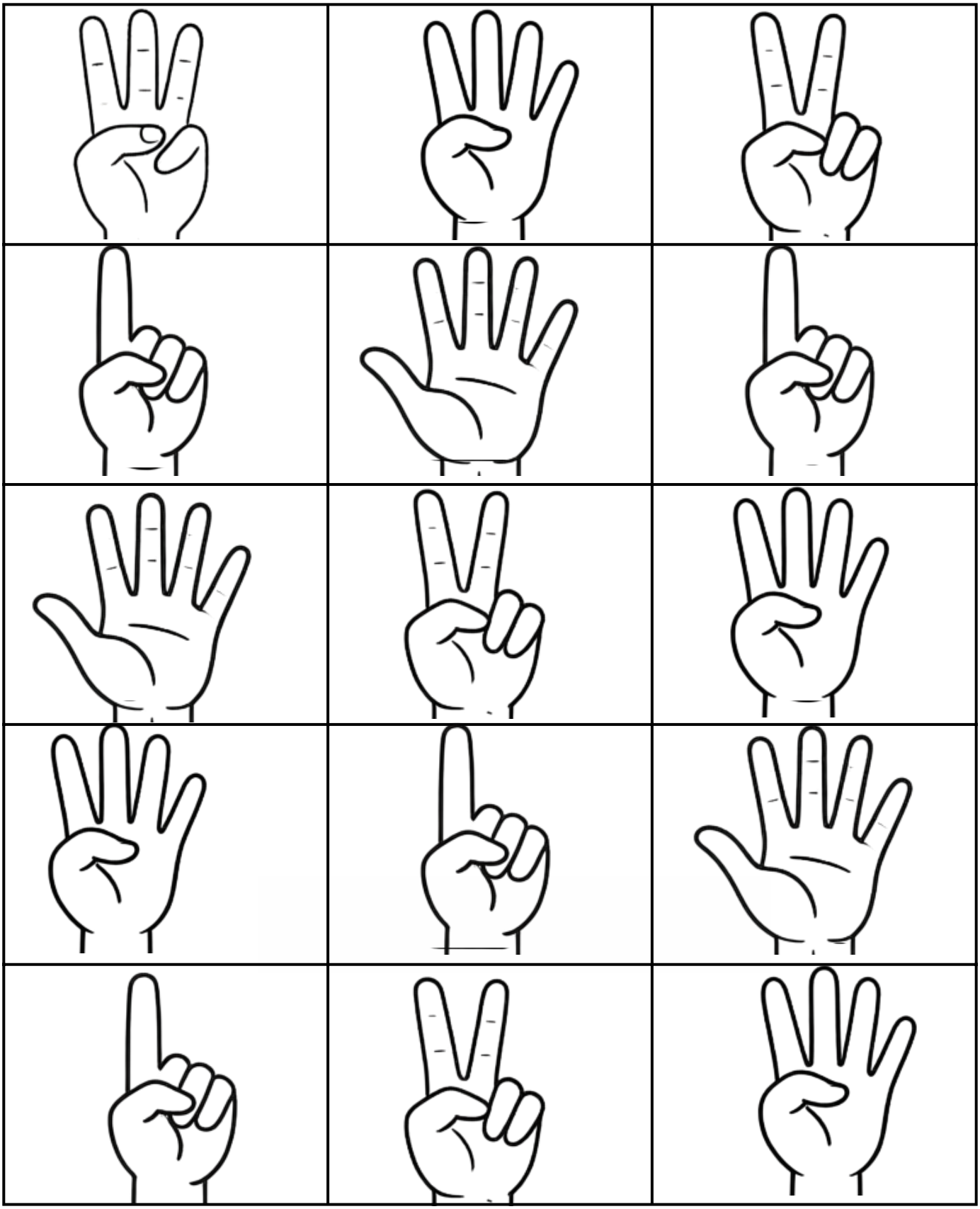

Find and color all the hands showing the number 4.

Name: _____

Count the fingers and trace the number.

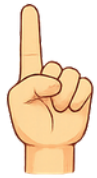	4	1	3	
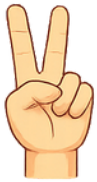	2	8	7	6
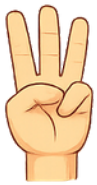	6	3	5	8
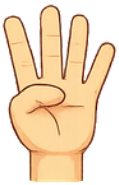	4	5	7	9
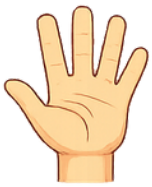	1	5	3	4
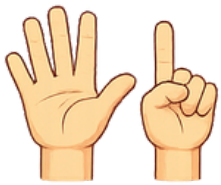	8	6	2	4
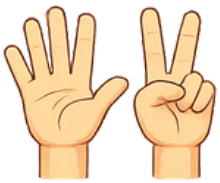	5	2	7	3
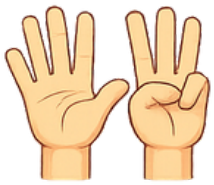	9	8	3	5
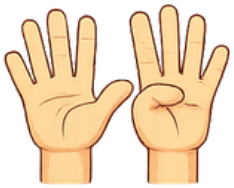	4	5	9	2

Name: _____

Which is larger?

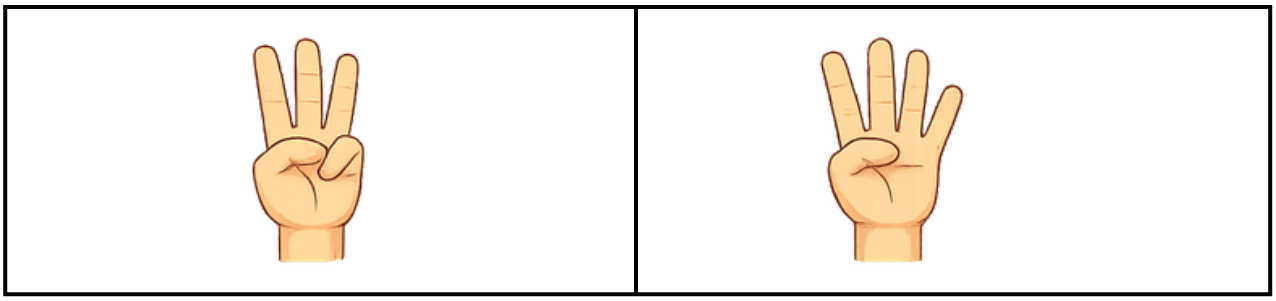

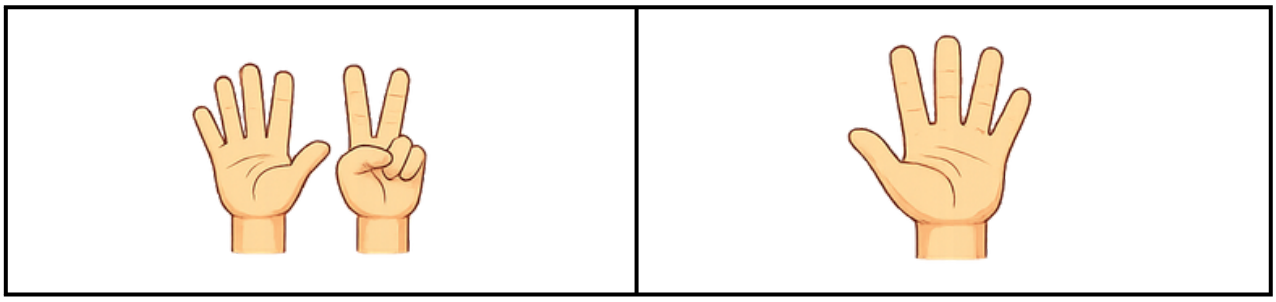

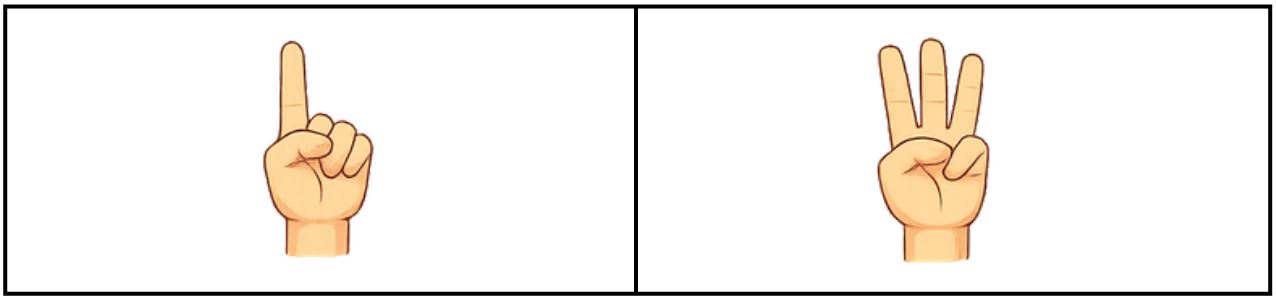

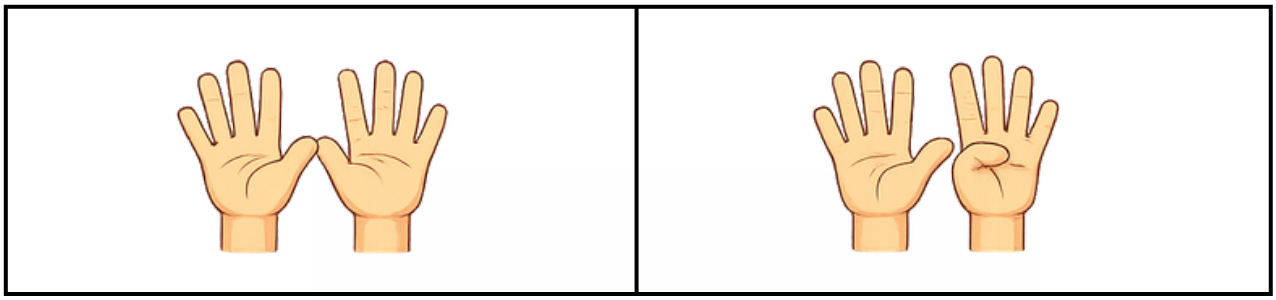

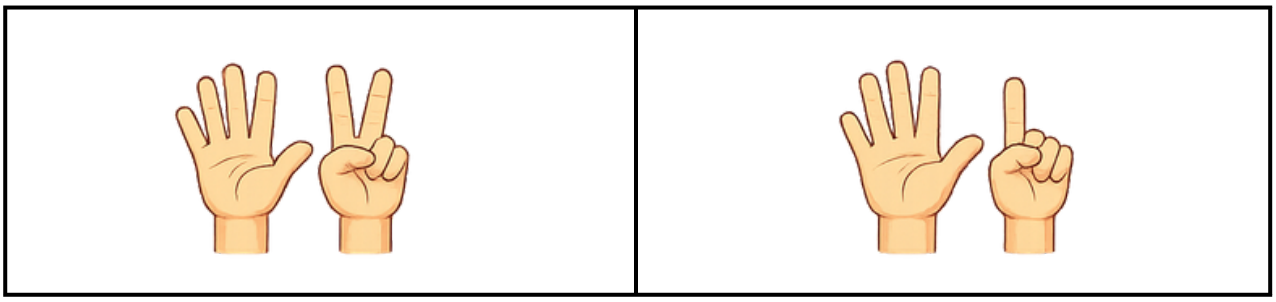

Circle the group with more fingers.

Name: _____

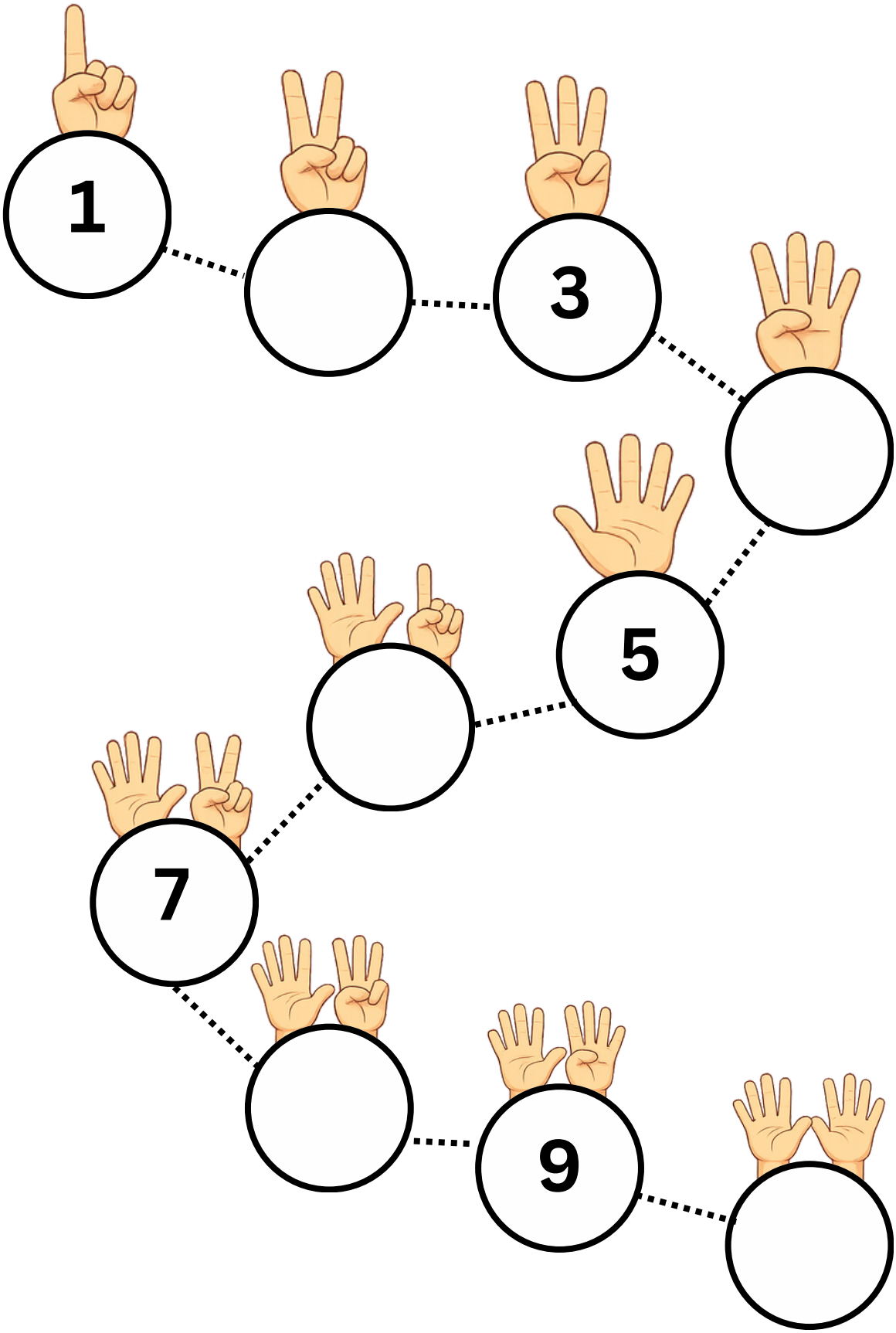

Fill in the missing number.