Name: _____

Add. Write the sum in the line.

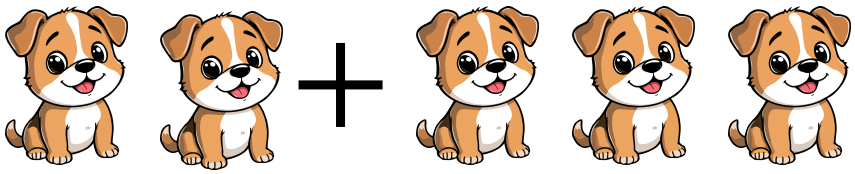

+ = _____

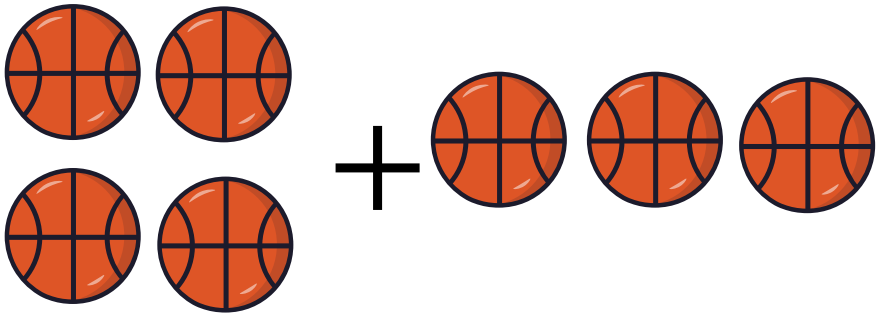

+ = _____

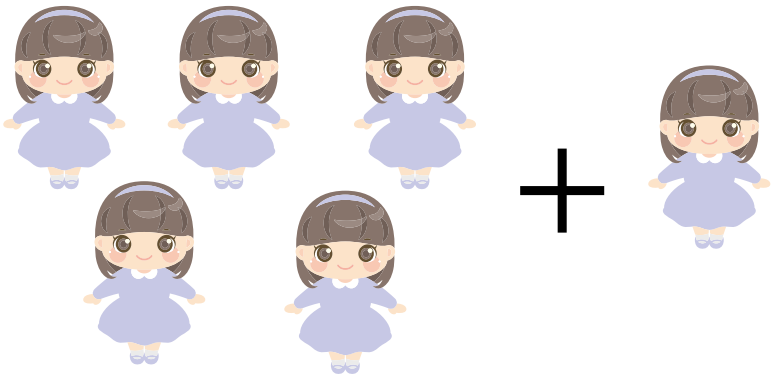

+ = _____

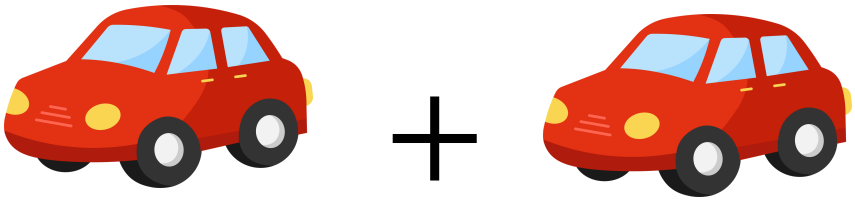

+ = _____

ArianneLearning Printables.com

Name:_____

Add. Write the sum in the box.

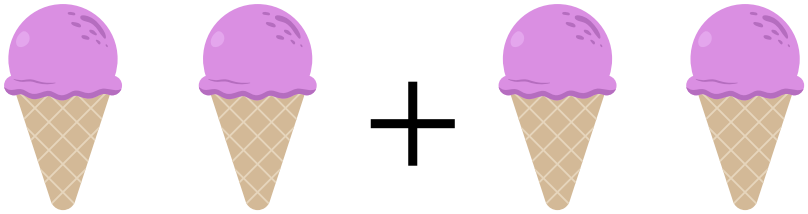

+ = ☐

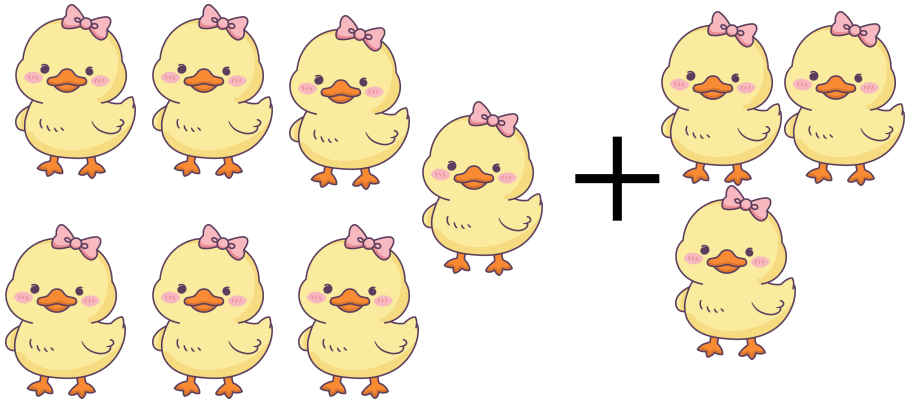

+ = ☐

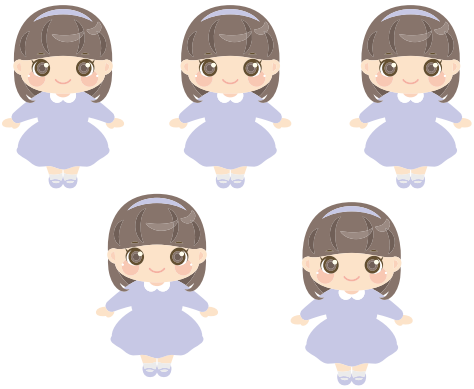

+ = ☐

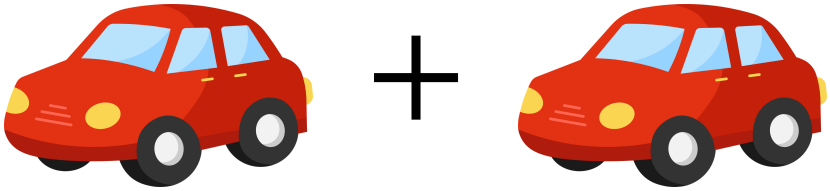

+ = ☐

ArianneLearning Printables.com

Name:_____

Add. Write the sum in the circle.

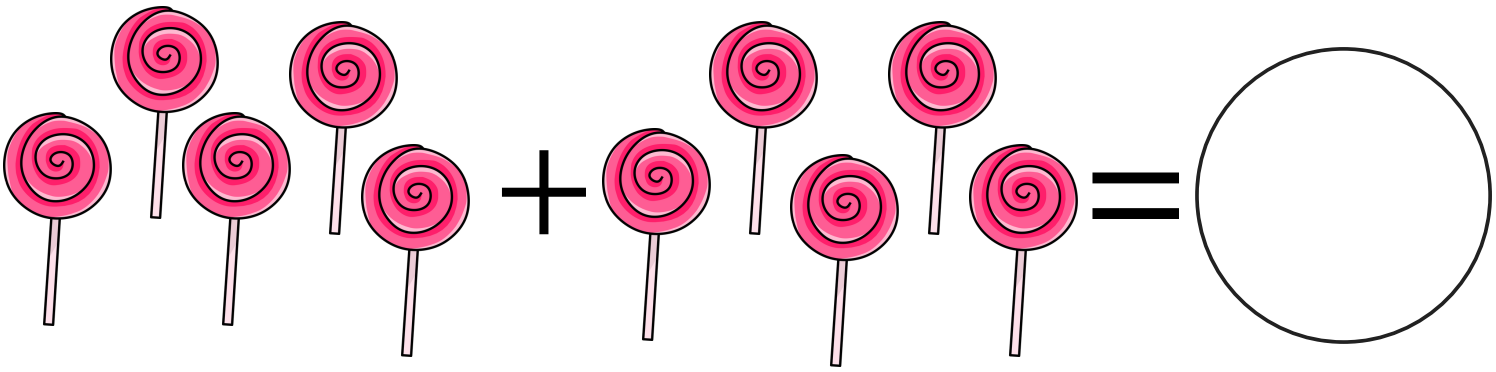

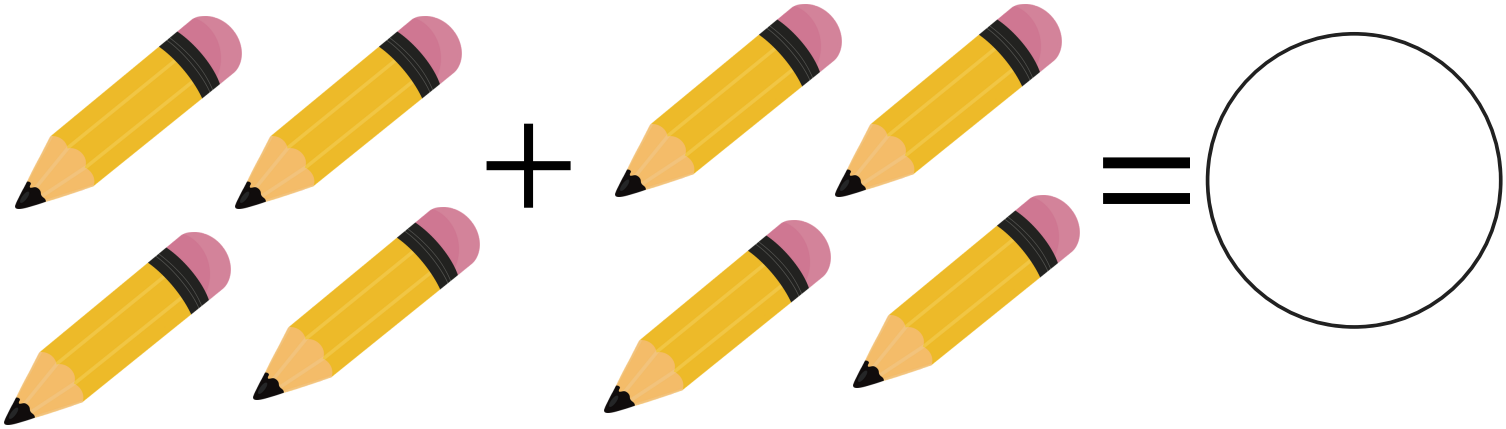

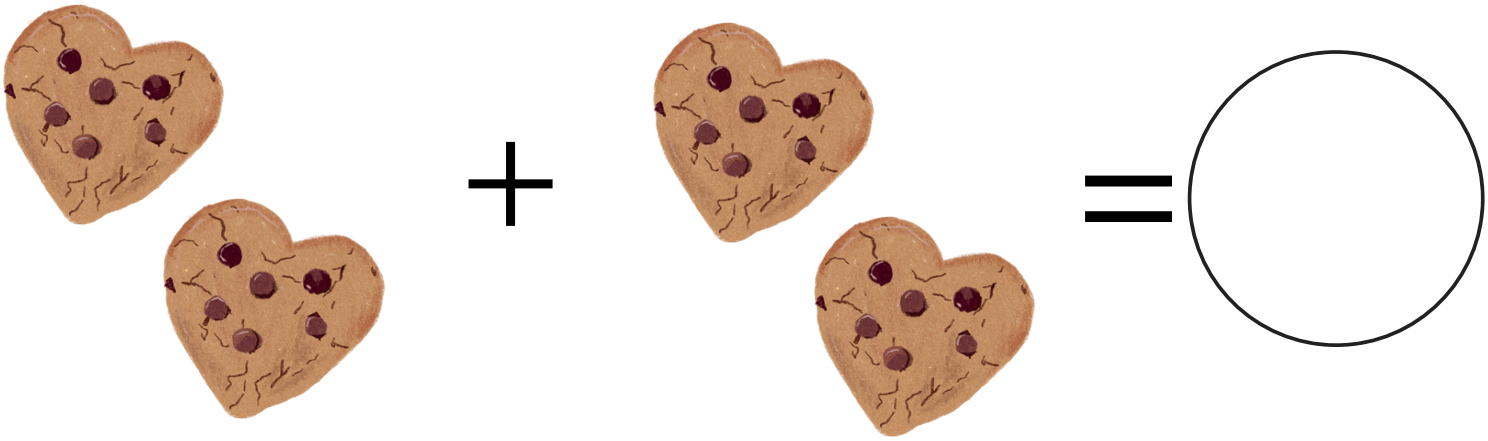

ArianneLearning Printables.com