Name: _____

SUBTRACTION- Fill out the box with the right answer.

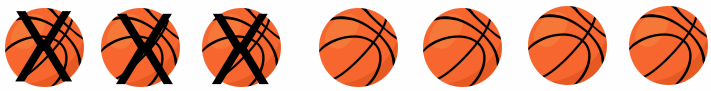

7 - 3 = ☐

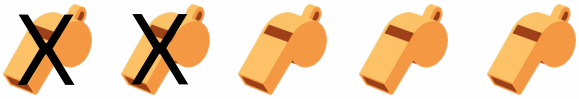

5 - 2 = ☐

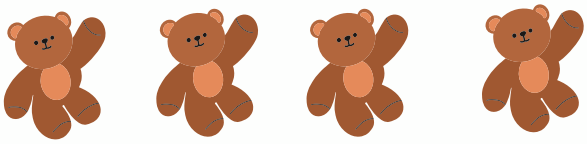

4 - 0 = ☐

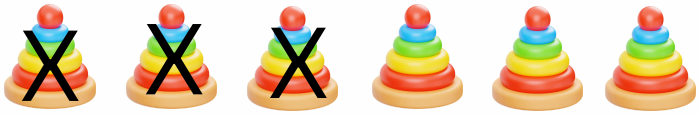

6 - 3 = ☐

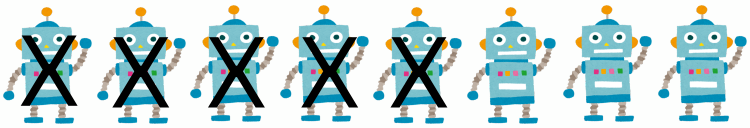

8 - 5 = ☐

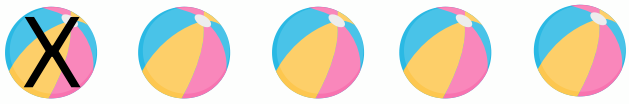

5 - 1 = ☐

ArianneLearning Printables.com